Name: _____

What time is it? ①

1.

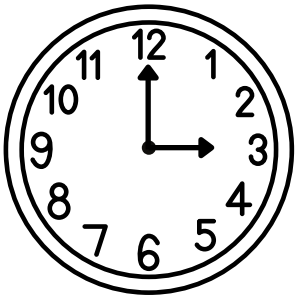

It is 3o'clock.

2.

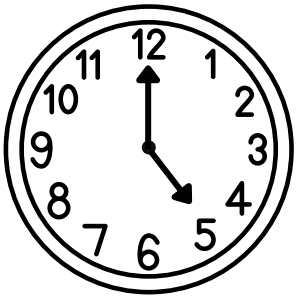

It is 5o'clock.

3.

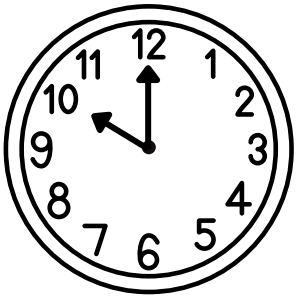

It is 10o'clock.

4.

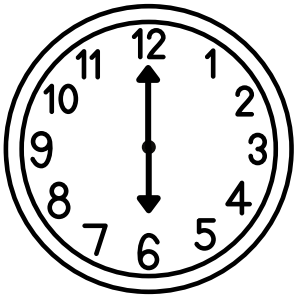

It is 6o'clock.

5.

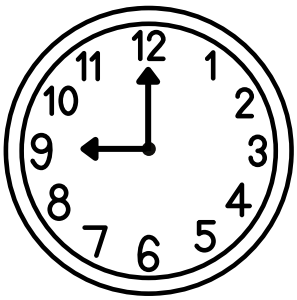

It is 9o'clock.